Double Dominoes to 20

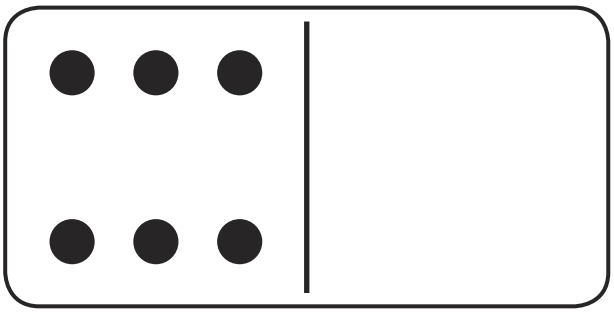

Double 6 is _____ .

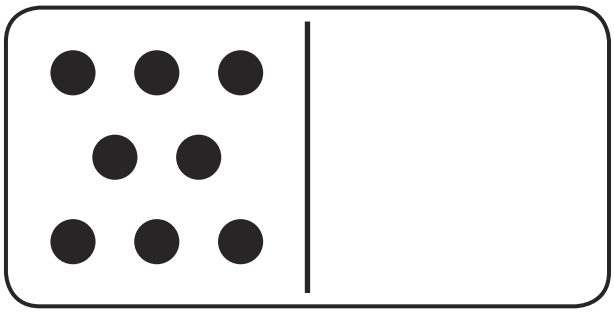

Double 8 is _____ .

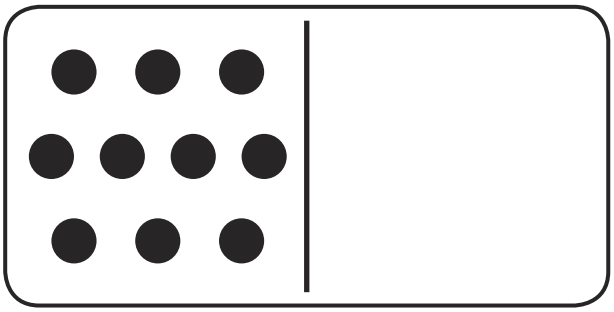

Double 10 is _____ .

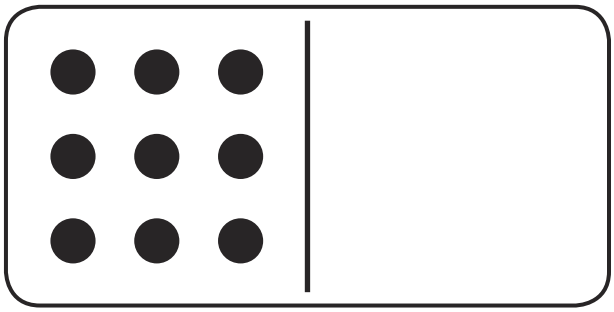

Double 9 is _____ .

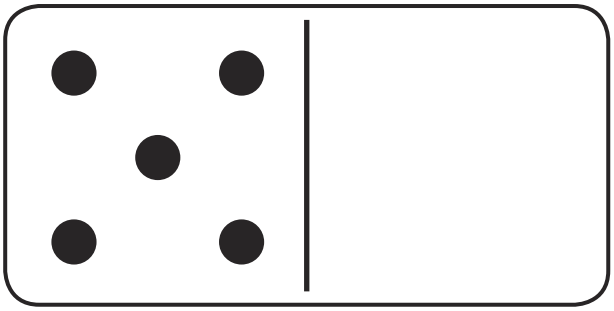

Double 5 is _____ .

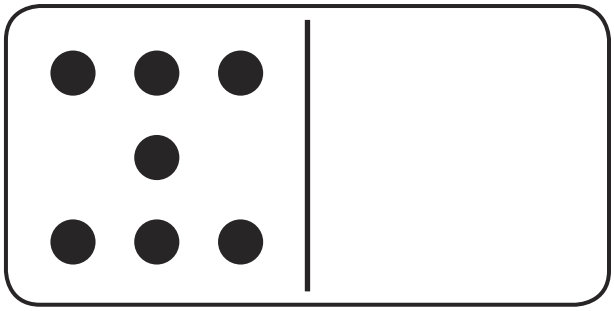

Double 7 is _____ .